Science Nine—Warning Symbols

1.

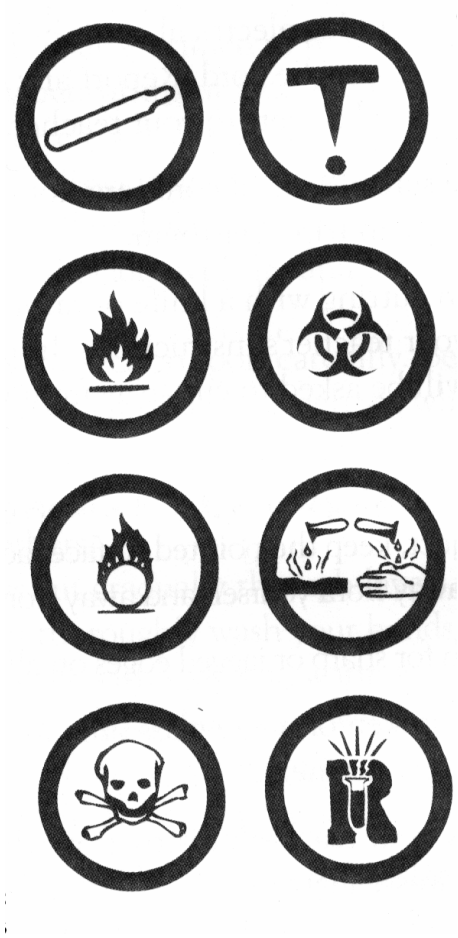

Label the following **WHMIS warning symbols**:

What do the letters in the word "WHMIS" stand for?

_____

2. Label the following **hazard symbols** and **borders**:

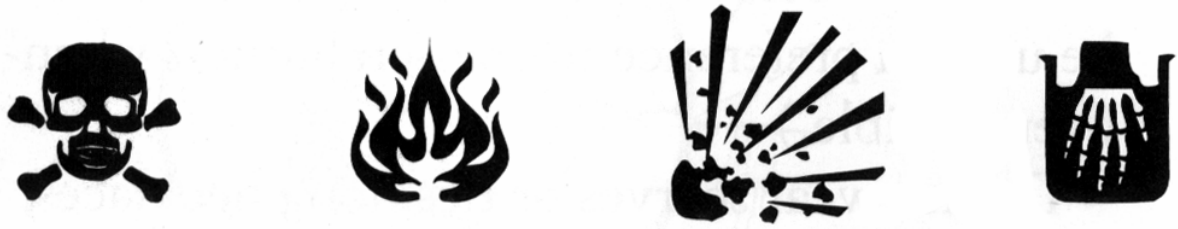

_____ _____ _____ _____

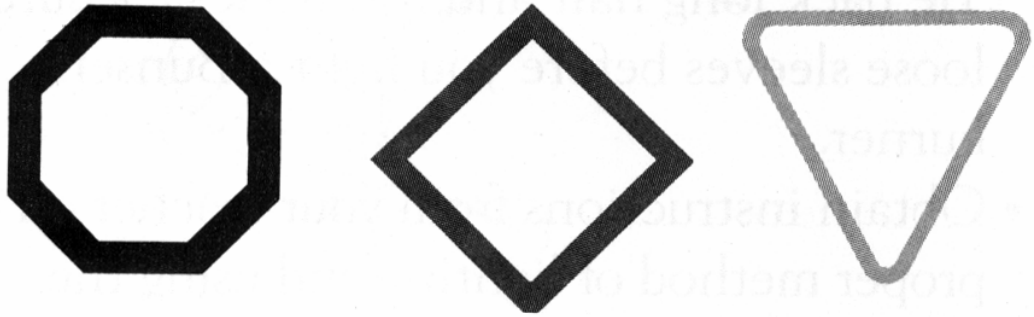

_____ _____ _____