Science 10 – Measuring Voltage

For each of the following voltmeters, state the voltage that would be read:

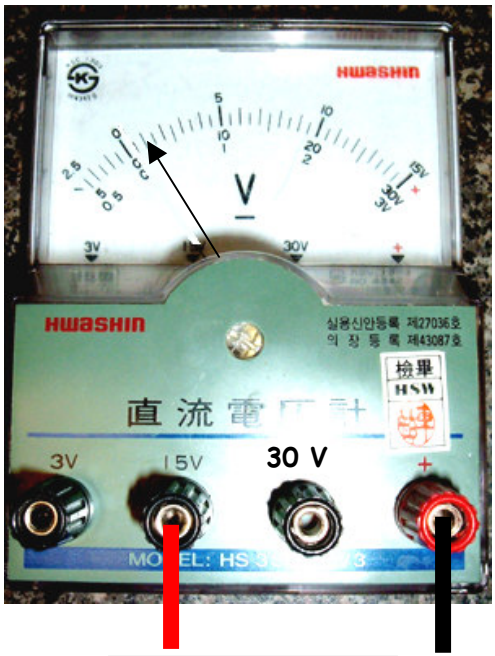

_____volts

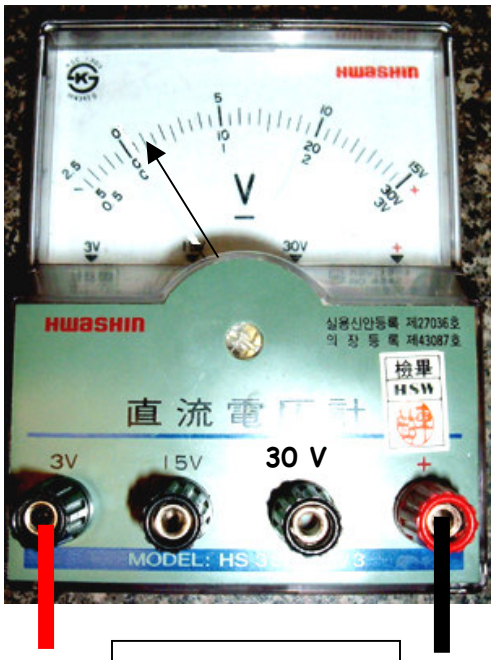

_____volts

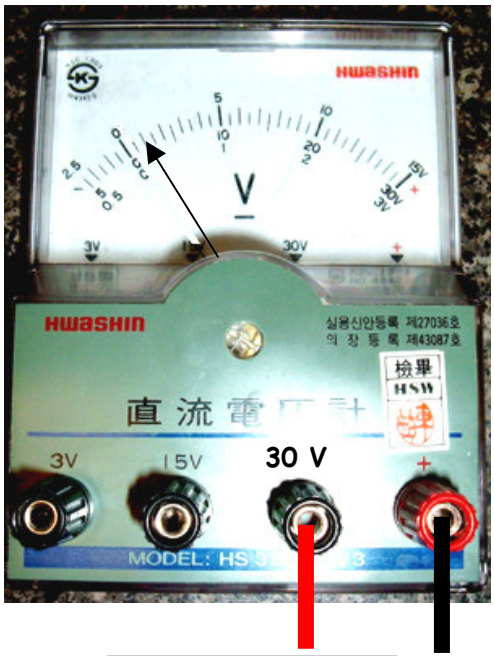

_____volts

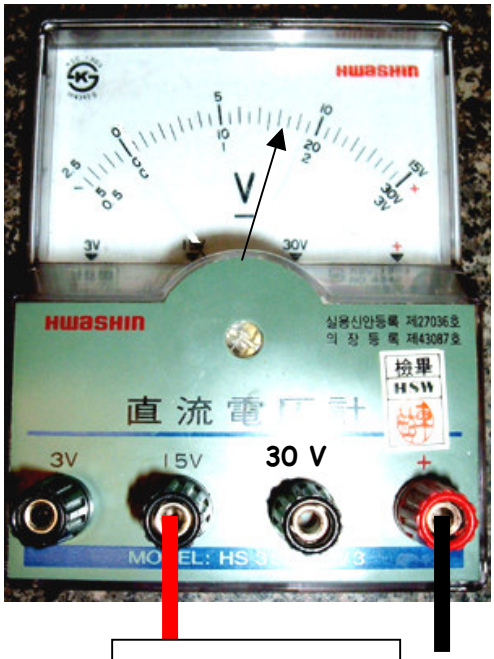

_____volts

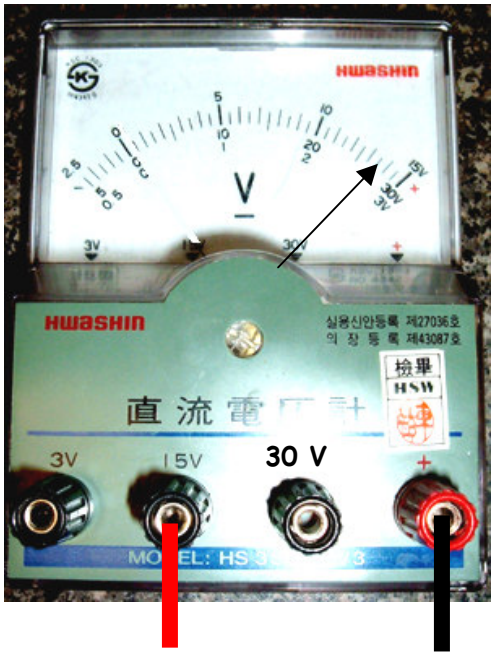

_____volts

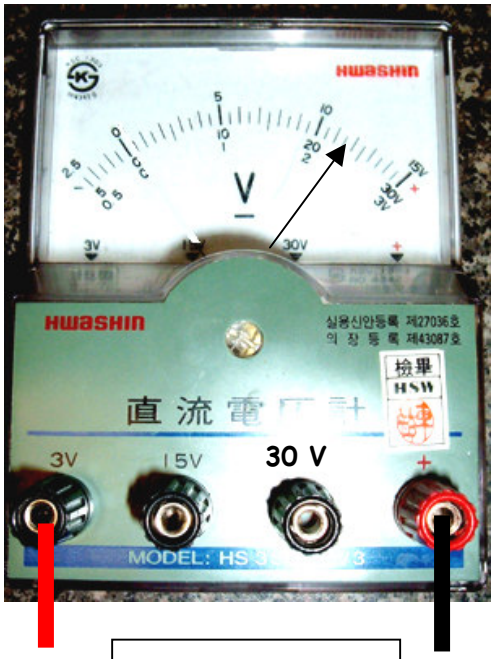

_____volts

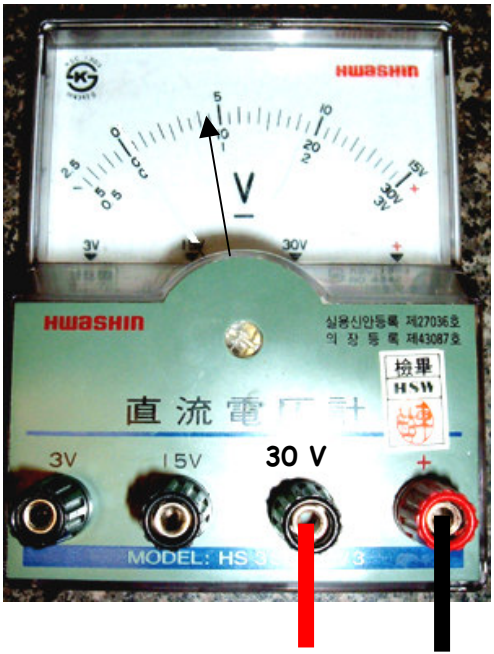

_____volts

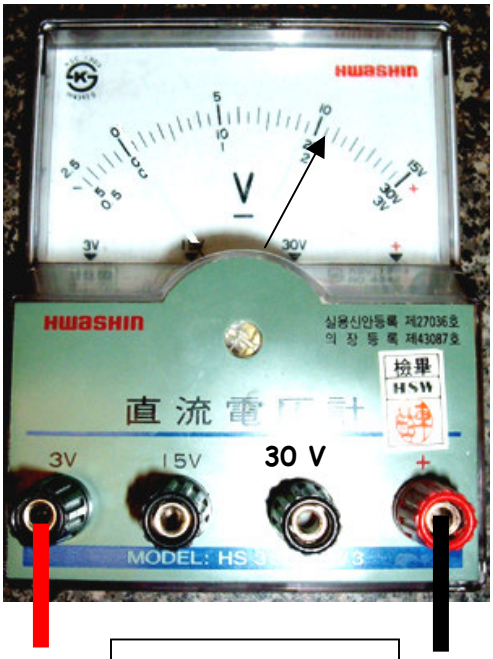

_____volts

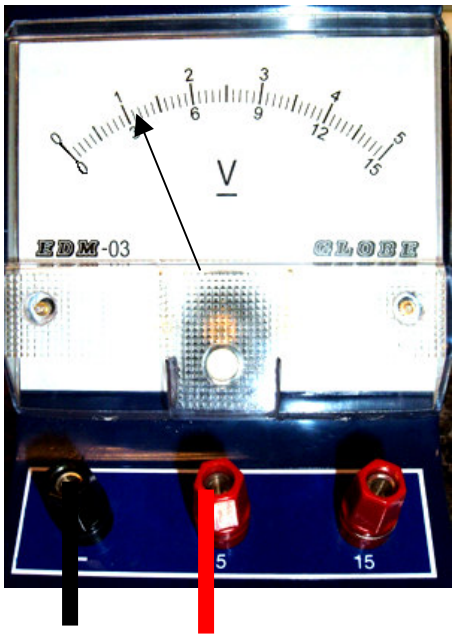

_____volts

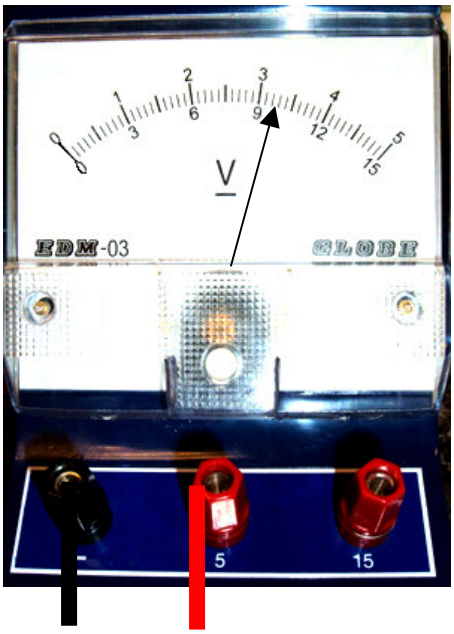

_____volts

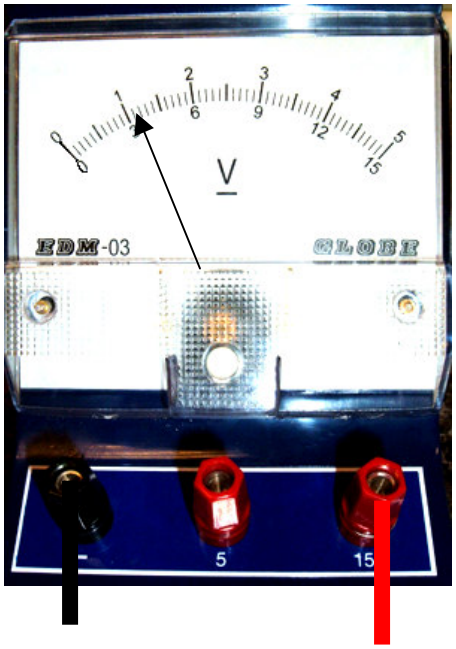

_____volts

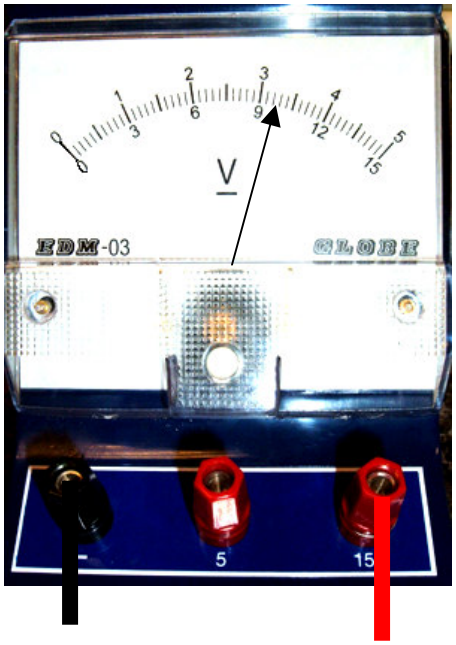

_____volts

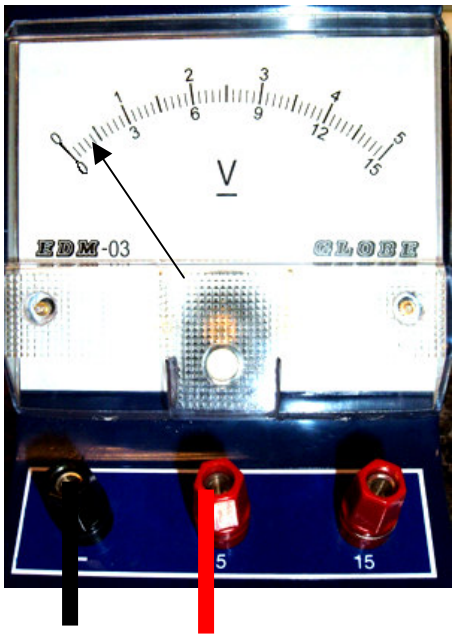

_____volts

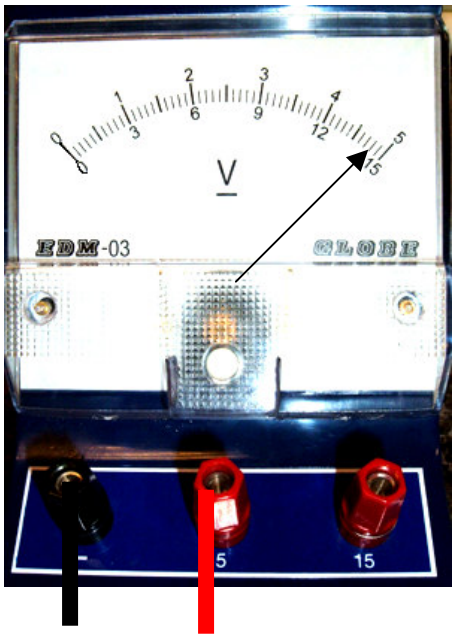

_____volts

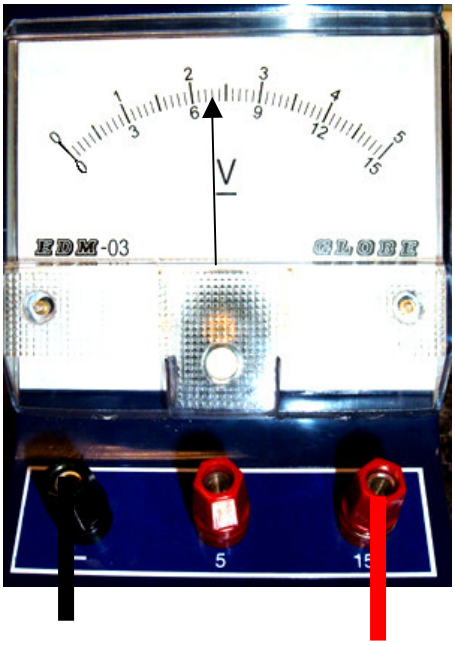

_____volts

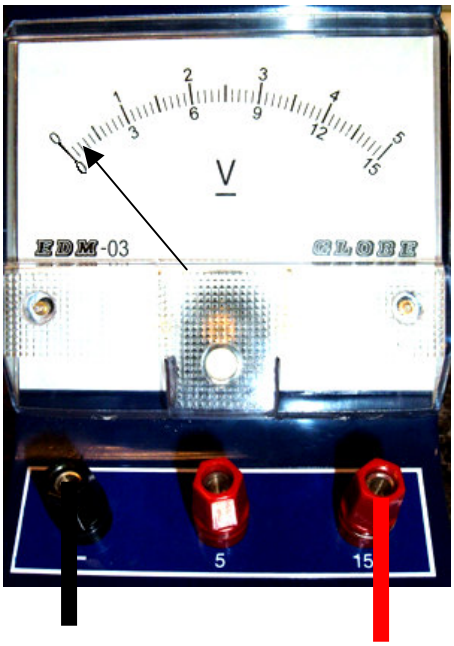

_____volts